Paper Reference 1ST0/1F
Pearson Edexcel
Level 1/Level 2 GCSE (9−1)

Statistics
PAPER 1
Foundation Tier

Wednesday 5 June 2024 – Afternoon

Data Booklet

In the boxes below, write your name, centre number and candidate number.

Surname					
Other names					
Centre Number					
Candidate Number					

V75436A

Pearson

THIS DATA BOOKLET MUST BE RETURNED WITH THE QUESTION PAPER AT THE END OF THE EXAMINATION.

INSTRUCTIONS

There may be spare copies of some data sheets in case you need them.

Contents

Page

5 Question 1(a) and 1(b)

6 Question 1(c)

7 Question 2 – Key

8 Question 2 – Diagram

(continued on the next page)

Contents continued.

Page

9 Question 3 – Table 1

10 Question 3 – Table 2

11 Question 3(d)

12 Question 5

13 Question 5(a) and 5(b)

14 Question 5(c)

15 Question 7

16 Question 8

17 Question 9 – Diagram 1

18 Question 9 – Diagram 2

19 Question 10

20 Question 11

(continued on the next page)

Contents continued.

Page

Spare copies

21 Question 1(a) and 1(b)

22 Question 2 – Key

23 Question 2 – Diagram

24 Question 3(d)

25 Question 5(a) and 5(b)

26 Question 11

Question 1(a) and 1(b)

KEY: ⊕ **represents 8 ice creams**

Flavour	Number of ice creams
Vanilla	⊕ ⊕ ◜
Strawberry	⊕ ⊕ ⊕
Chocolate	

Question 1(c)

KEY: 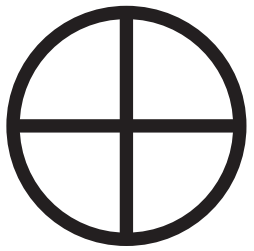 **represents 20 ice creams**

Flavour	Number of ice creams
Vanilla	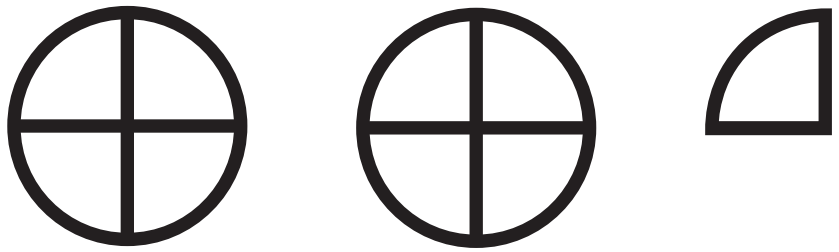
Strawberry	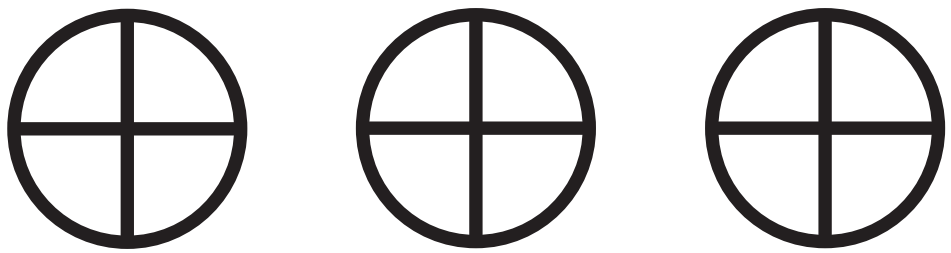
Chocolate	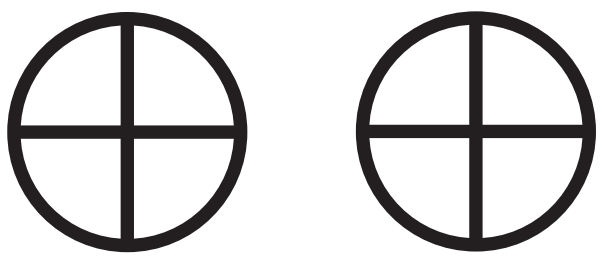

Question 2 – Key

KEY:

⊡ 2003 ▨ 2013

A France

B United Kingdom

C Germany

D Belgium

E The Netherlands

F Italy/Spain

G Others

Question 2

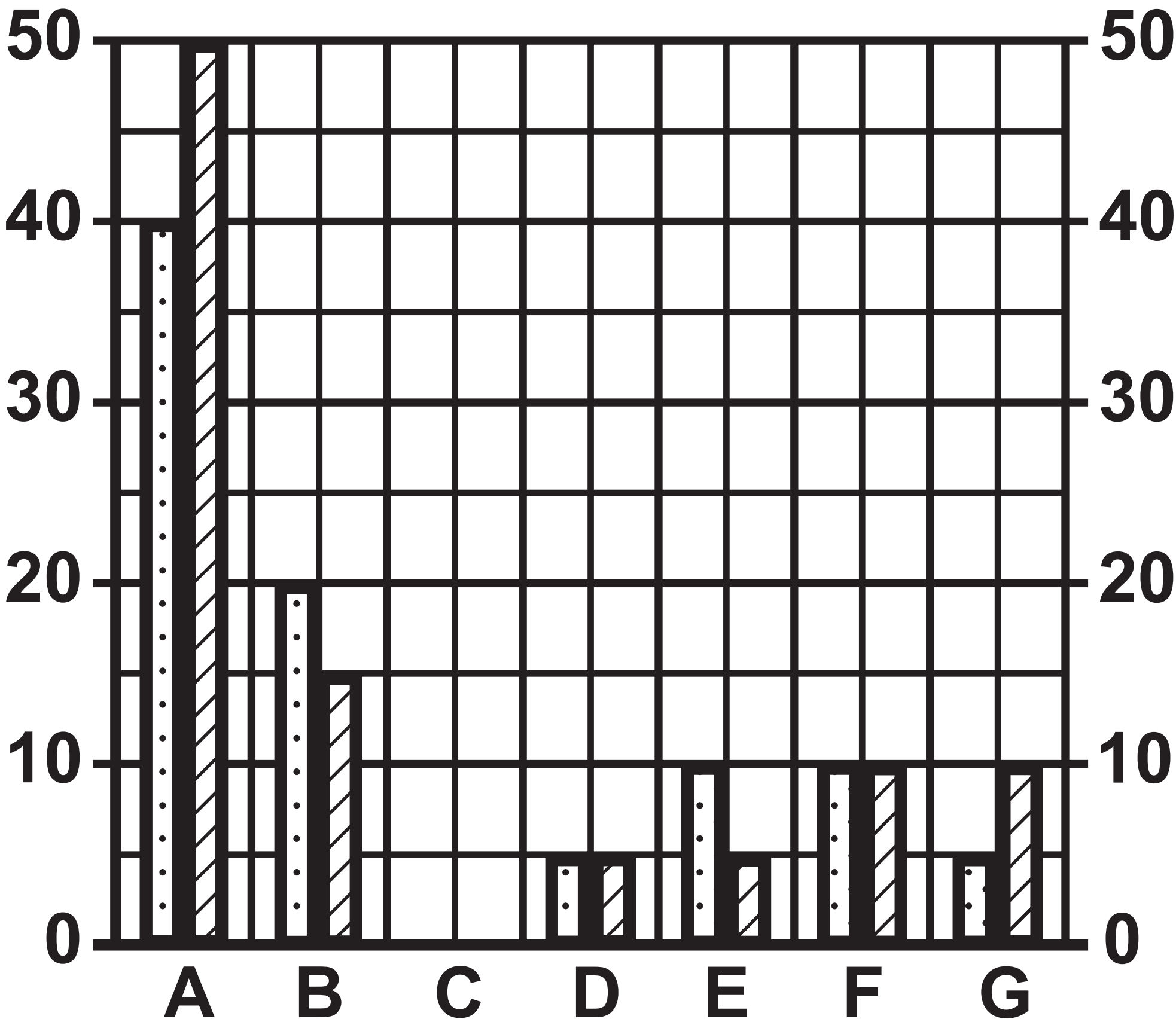

– Diagram

Question 3 – Table 1

Emmerdale Year	Total number of episodes	Highest viewing figure (millions)	Lowest viewing figure (millions)
2015	291	6·53	4·04
2016	308	8·03	4·95
2017	302	7·54	5·01
2018	119	7·72	5·72

Question 3 – Table 2

Eastenders Year	Total number of episodes	Highest viewing figure (millions)	Lowest viewing figure (millions)
2015	209	9·87	5·43
2016	210	9·47	4·83
2017	209	8·41	4·19
2018	206	7·81	4·56

Question 3(d)

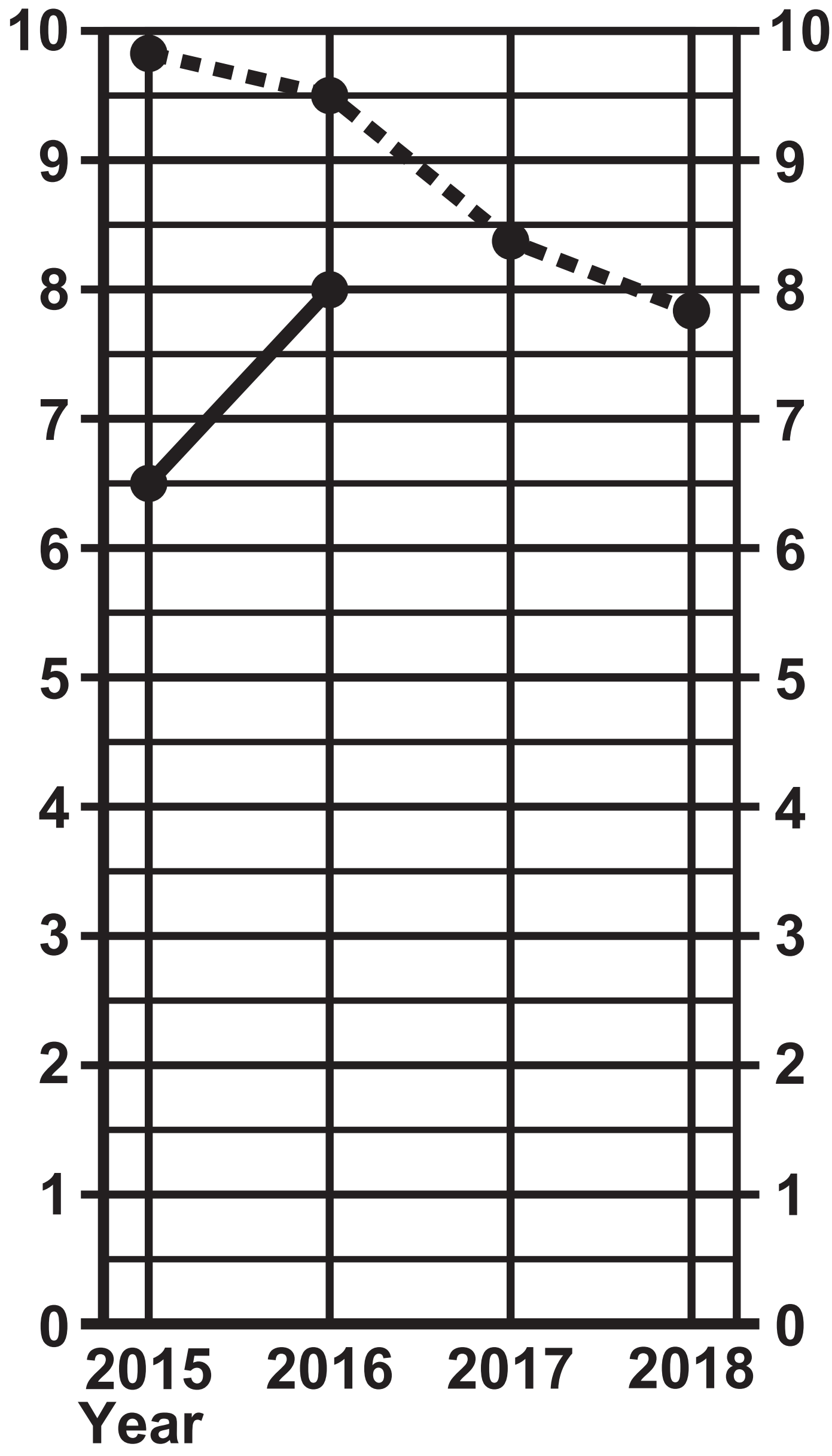

KEY:

Highest viewing figures Emmerdale

Highest viewing figures Eastenders

Question 5

A

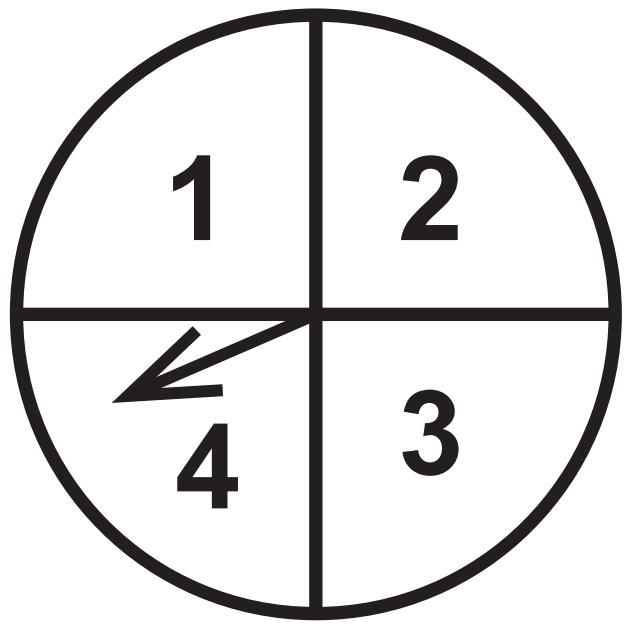

B

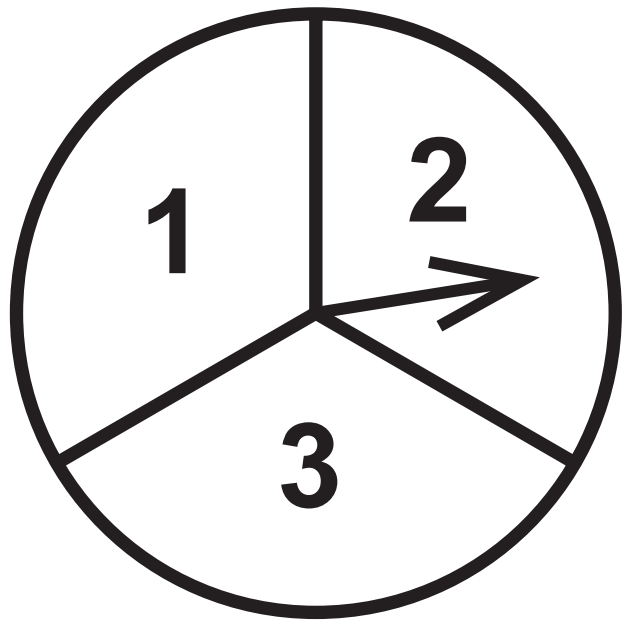

Question 5(a) and 5(b)

		Score on spinner B		
		1	2	3
Score on spinner A	1			
	2		4	
	3			6
	4	5		

Question 5(c)

Score	Frequency
1	60
2	18
3	27
4	15

Question 7

KEY:

- Houses
- Flats
- Bungalows
- Other

Harrogate

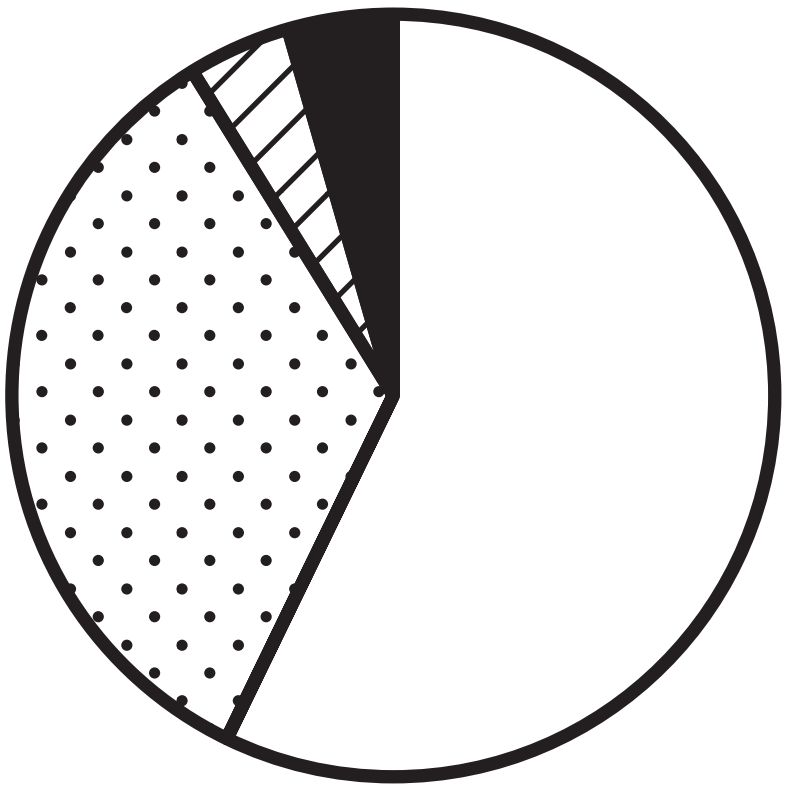

South Shields

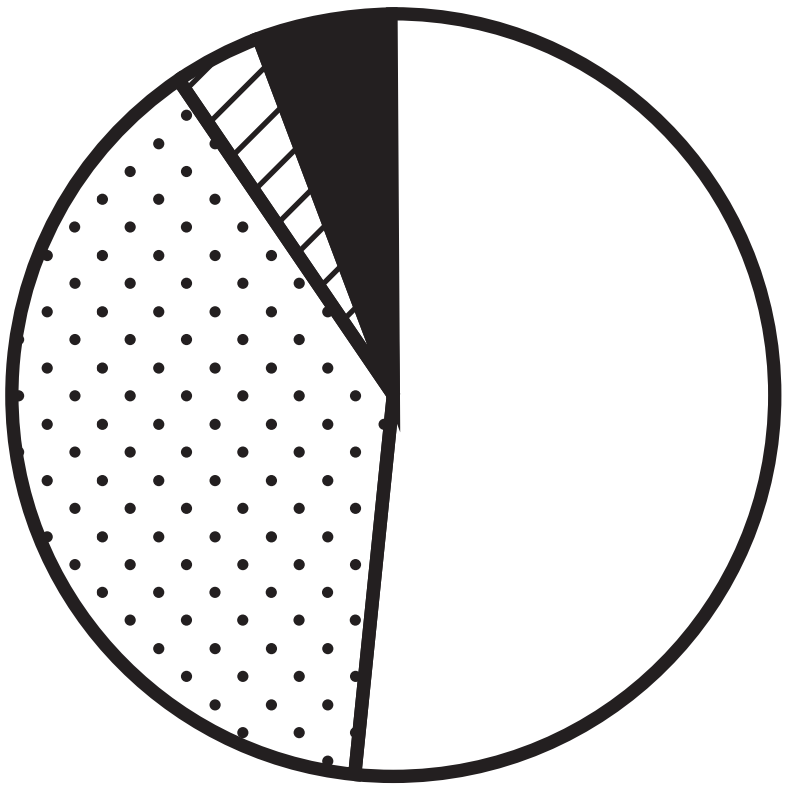

Question 8

Length of fjord (L km)	Frequency
$0 \leq L < 50$	199
$50 \leq L < 100$	17
$100 \leq L < 150$	12
$150 \leq L < 200$	3
$200 \leq L < 250$	1

Question 9

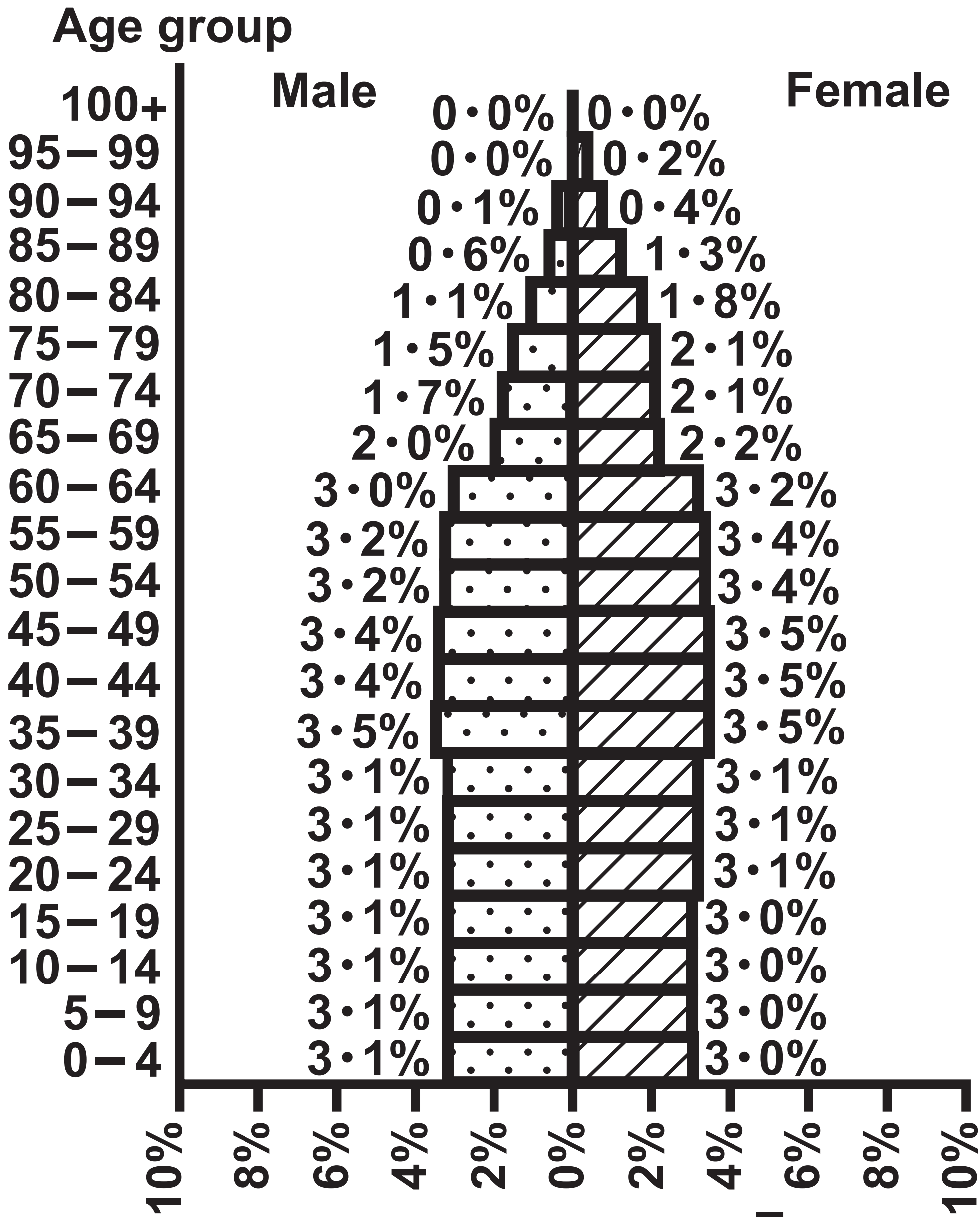

– Diagram 1

2010 France
Population 62 444 566

Turn over

Question 9

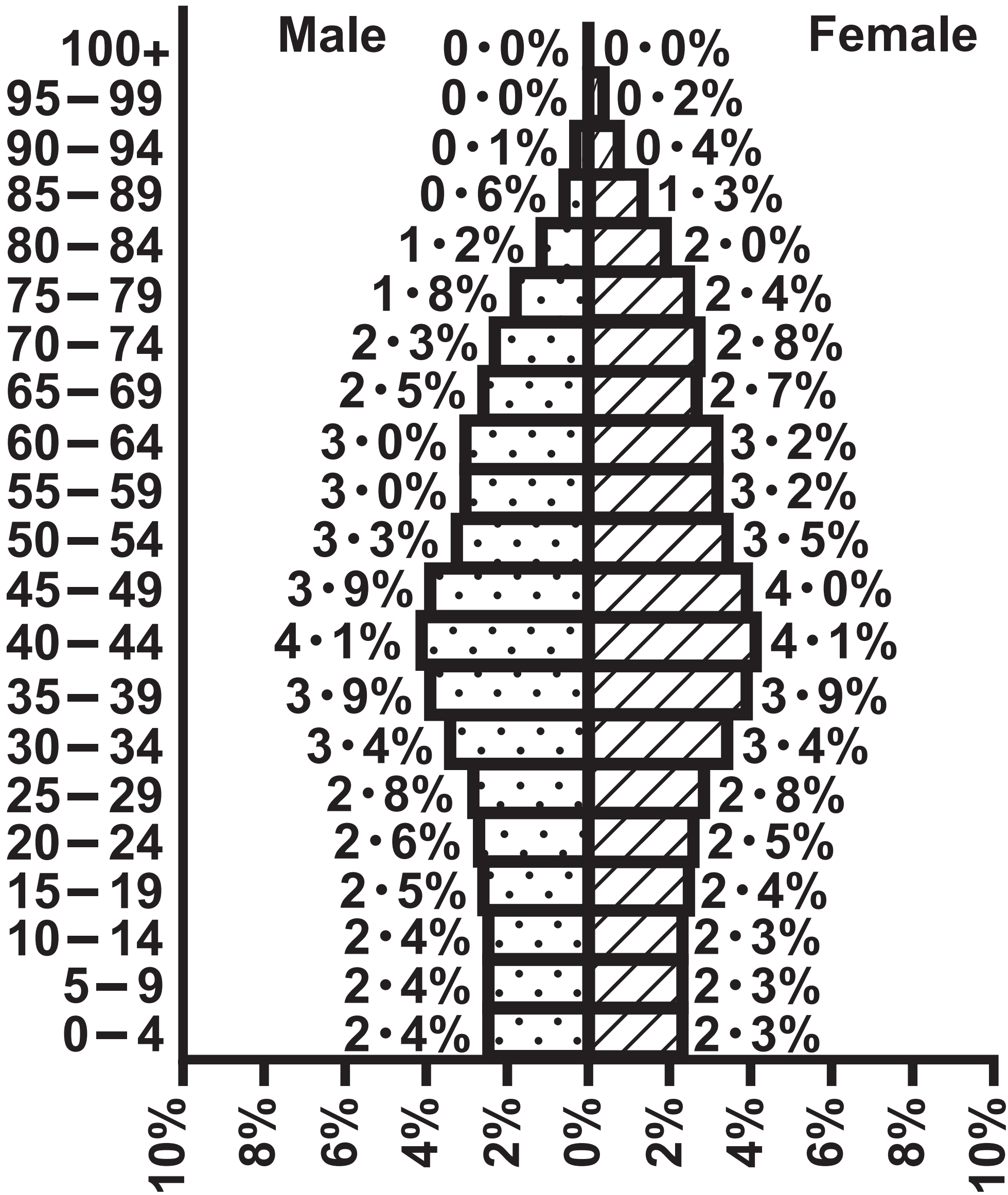

– Diagram 2

2010 Italy
Population 59 822 450

Question 10

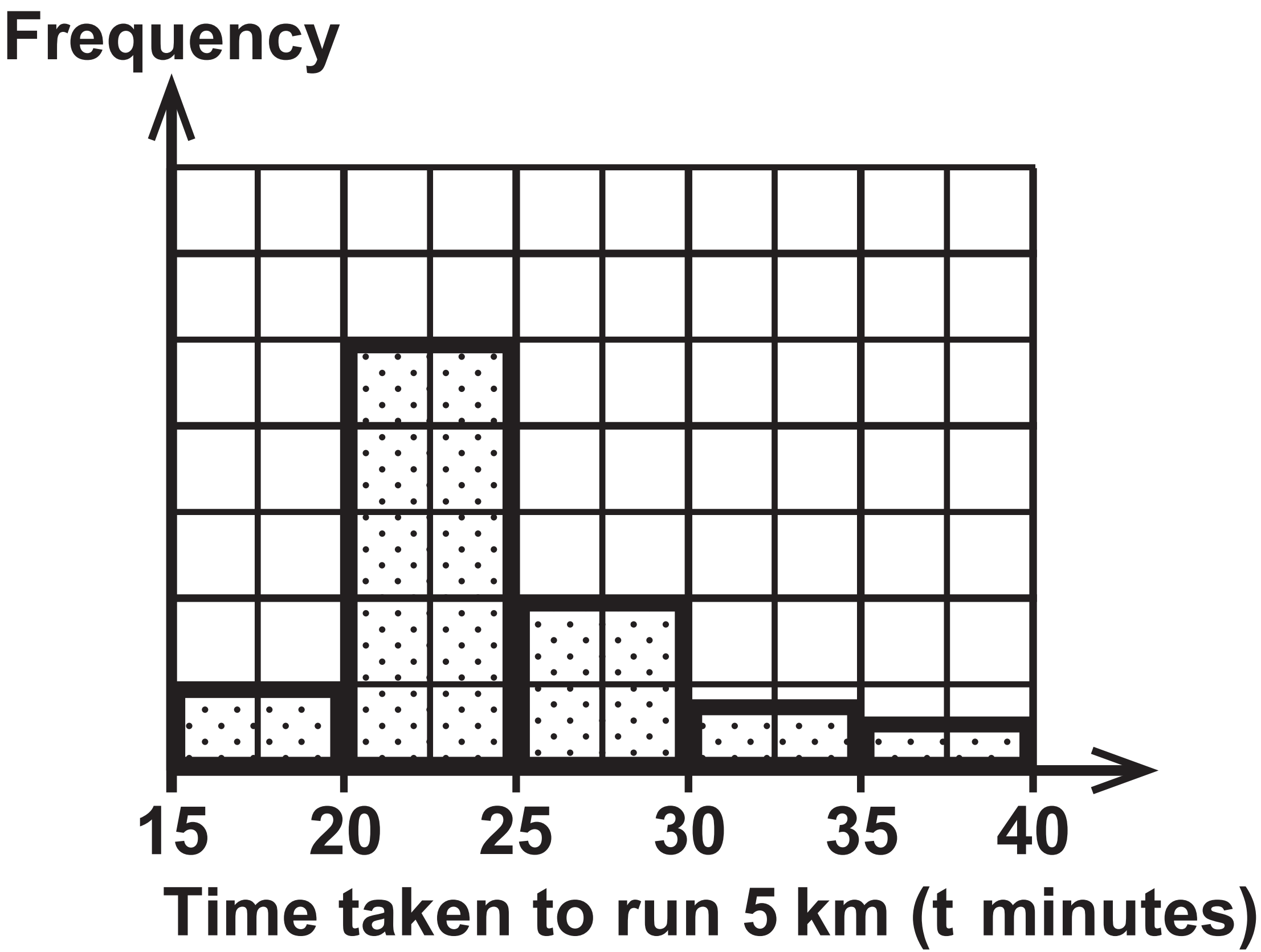

Question 11

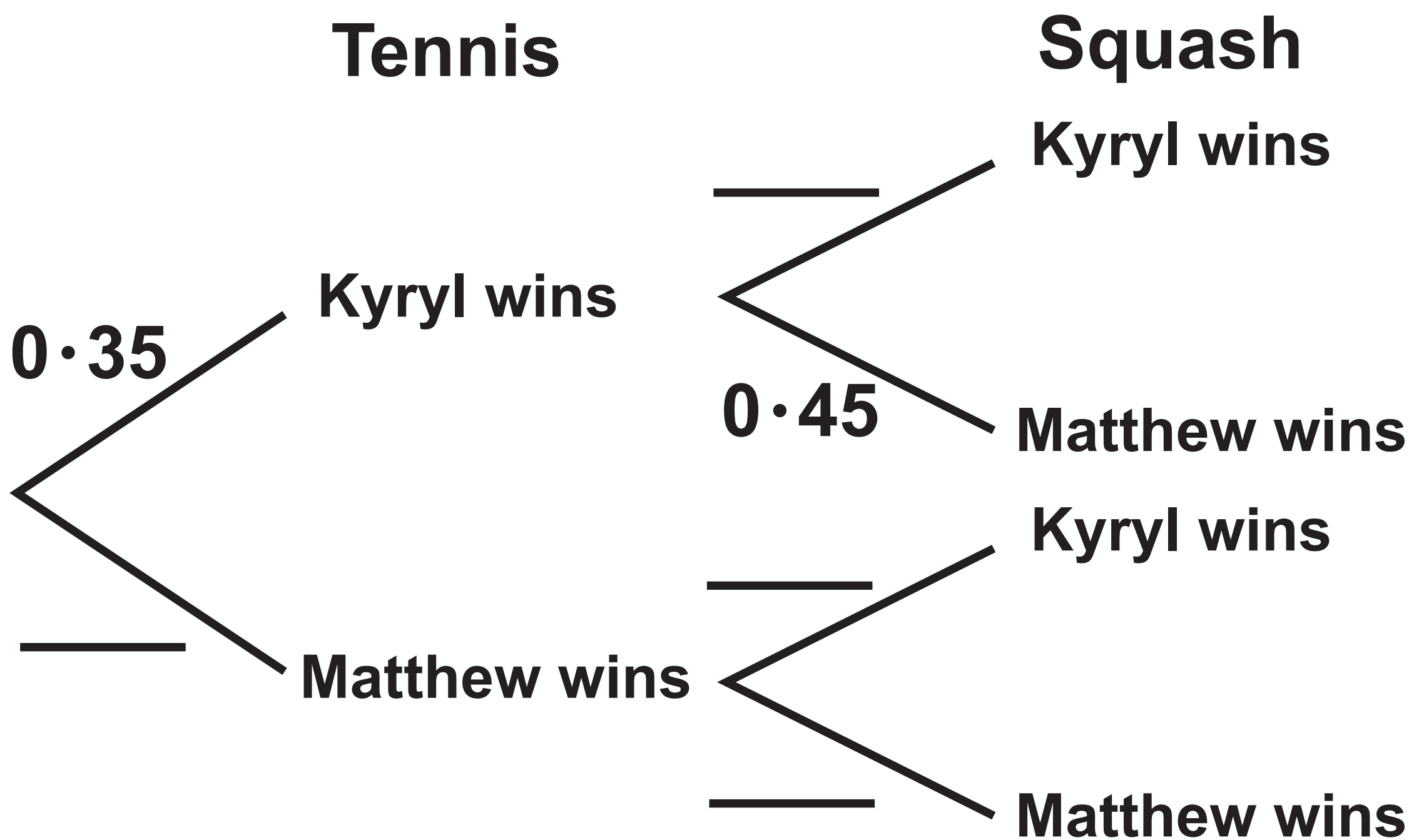
Tennis
Squash
Kyryl wins
0·35
0·45
Kyryl wins
Matthew wins
Kyryl wins
Matthew wins
Matthew wins

Question 1(a) and 1(b)

KEY: ⊕ **represents 8 ice creams**

Flavour	Number of ice creams
Vanilla	⊕ ⊕ ◜
Strawberry	⊕ ⊕ ⊕
Chocolate	

Question 2 – Key

KEY:

⊡ 2003 ▨ 2013

A France

B United Kingdom

C Germany

D Belgium

E The Netherlands

F Italy/Spain

G Others

Question 2 – Diagram

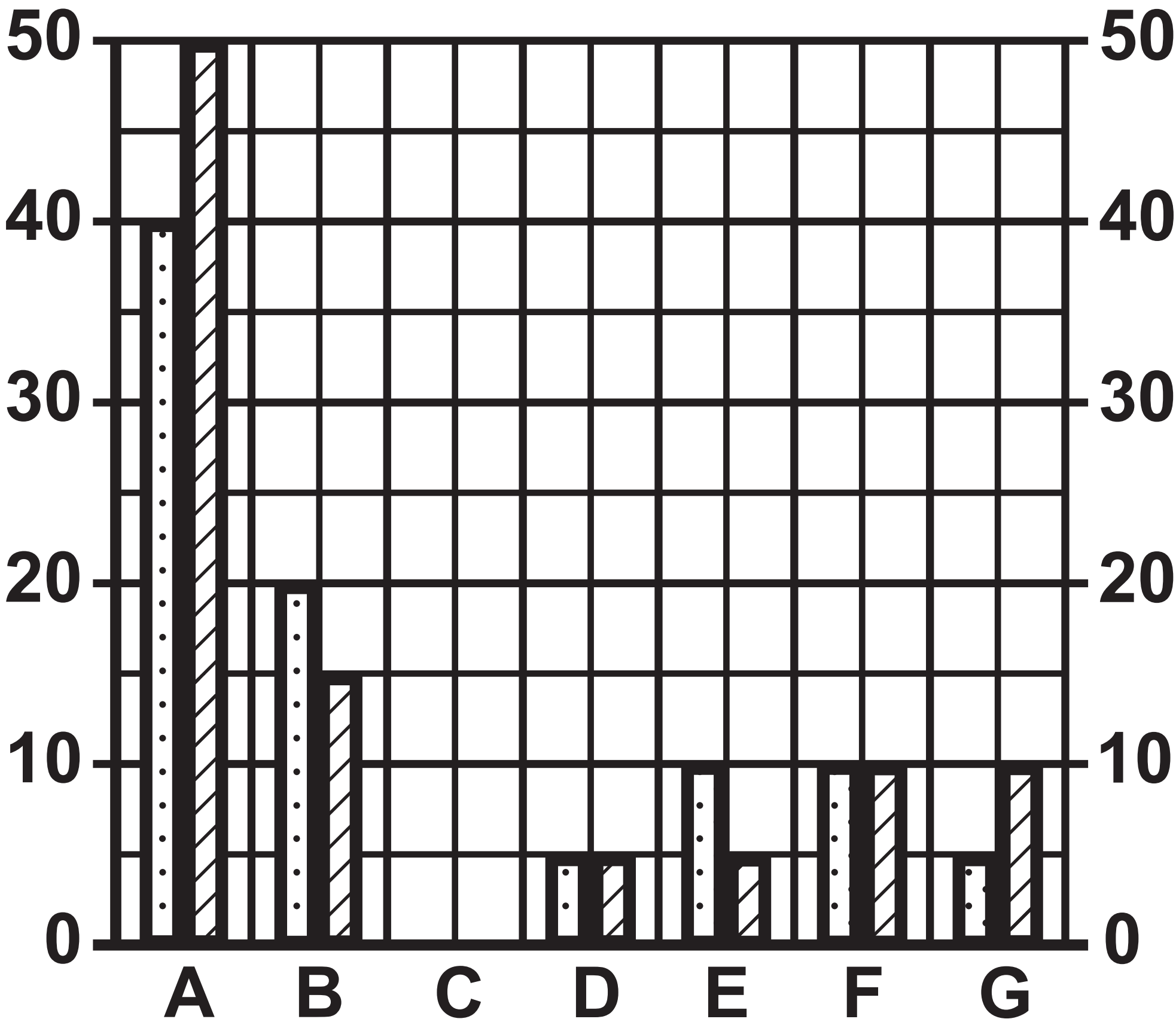

Question 3(d)

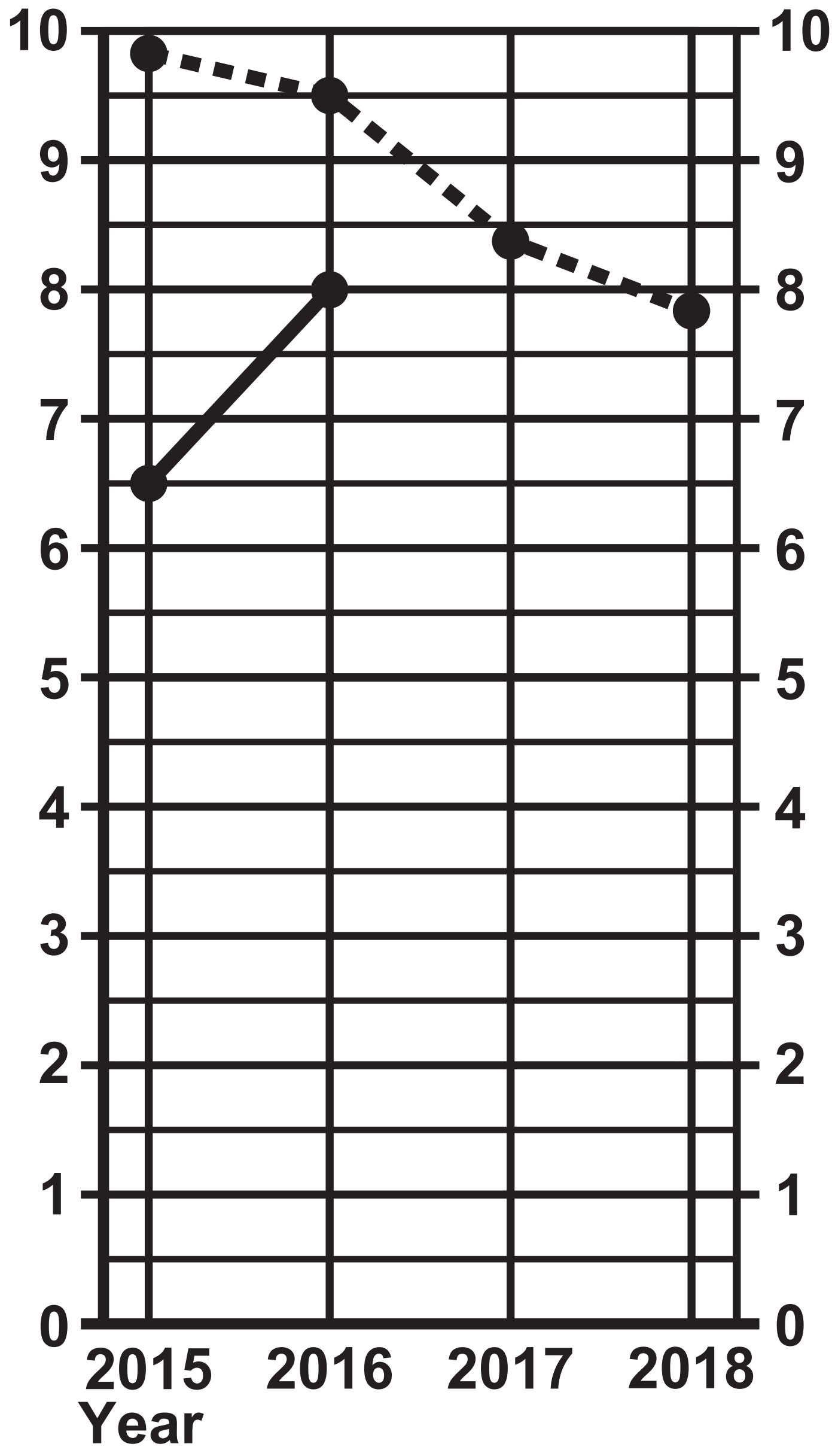

KEY:

Highest viewing figures Emmerdale

Highest viewing figures Eastenders

Question 5(a) and 5(b)

		Score on spinner B		
		1	2	3
Score on spinner A	1			
	2		4	
	3			6
	4	5		

Question 11

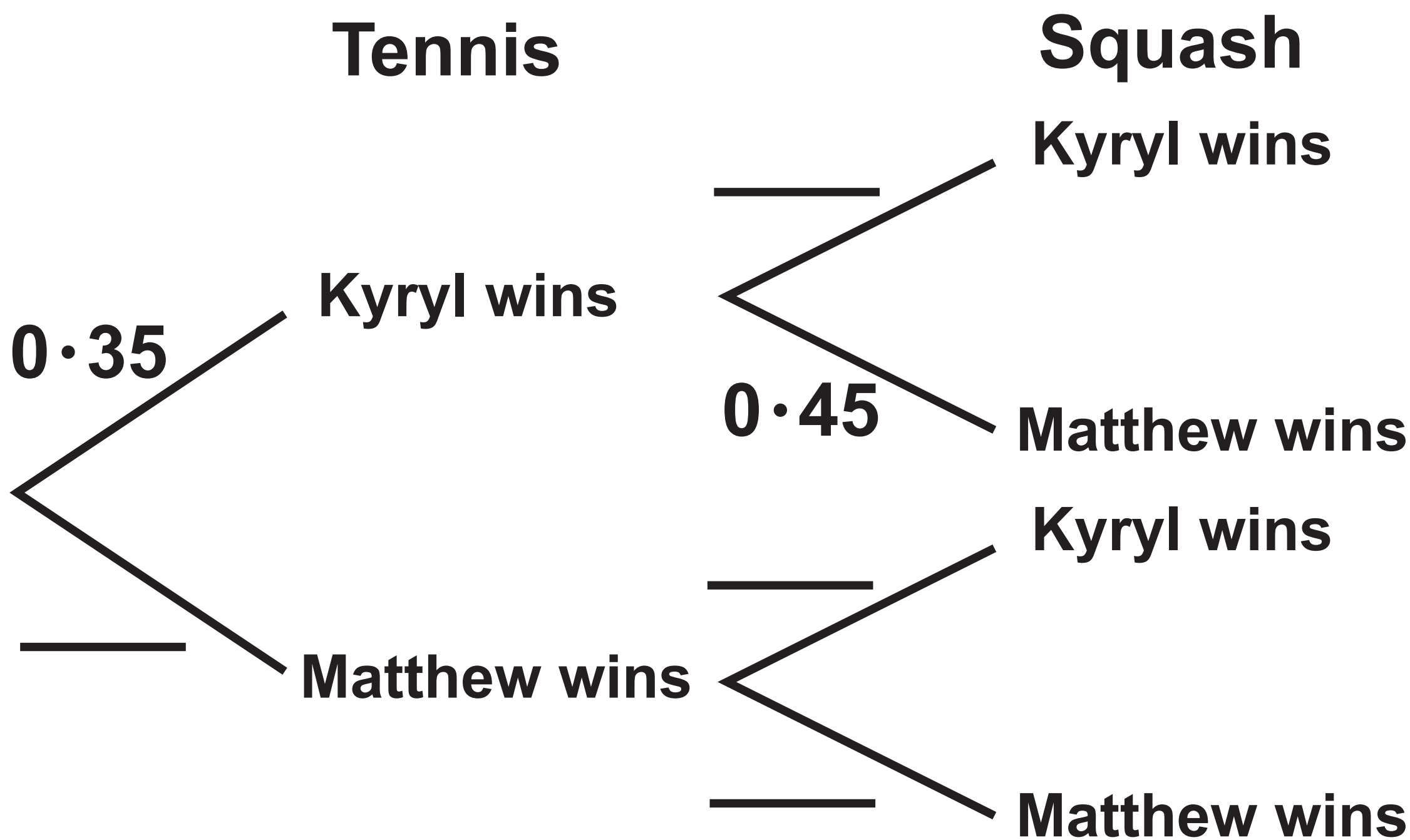
Tennis
Squash
Kyryl wins
0·35
Kyryl wins
0·45
Matthew wins
Kyryl wins
Matthew wins
Matthew wins

Sources

(Source adapted from:
https://www.dlpguide.com/)
(Source: https://eastenders.fandom.com/
wiki/EastEndersWiki
https://emmerdale.fandom.com/
wiki/Emmerdale_Wiki)
(Source: www.rightmove.co.uk)
(Source: https://en.wikipedia.org/wiki/List_
of_Norwegian_fjords)
(Source: www.populationpyramid.net)